Pictorial Representation of Multiplication

Pictorial Multiplication

Step 1:

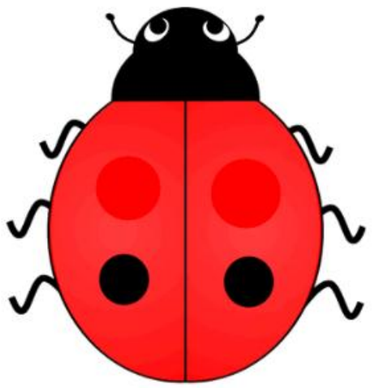

How many spots on the ladybird?

Pictorial Multiplication

Step 2:

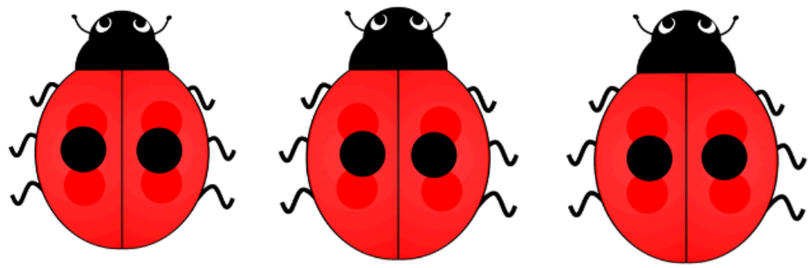

How many lots of 2 are there?

Pictorial Multiplication

Step 3:

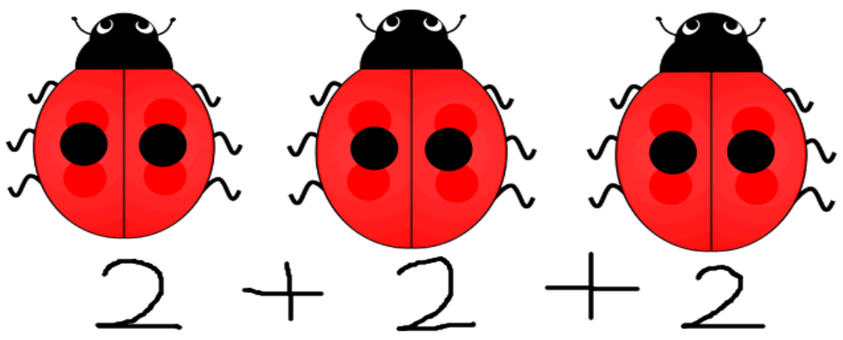

How can we write this down?

Step 4:

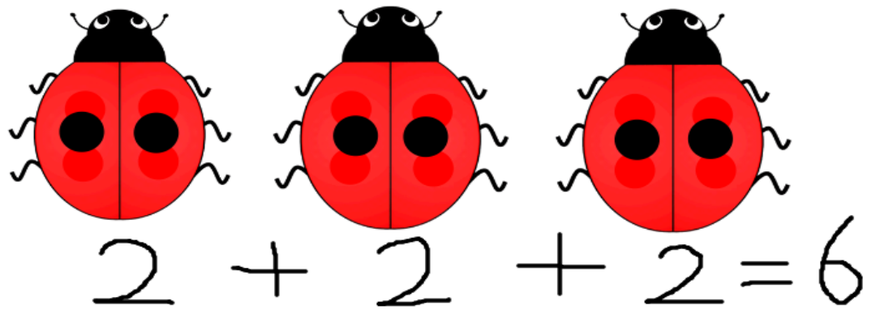

How many spots are there altogether?