Pictorial Addition (+)

Step One: How many on each side?

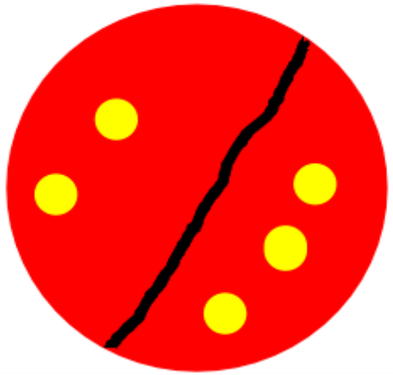

Step two: How many altogether? Record the answer

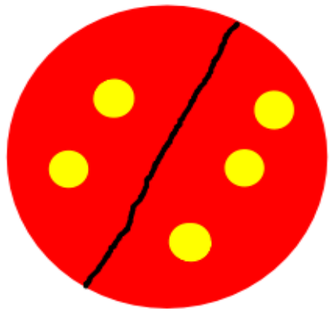

5

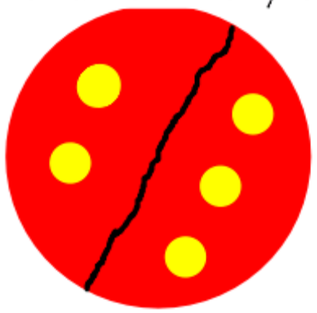

Step three: Write how many on each side and how many altogether

2 3 5

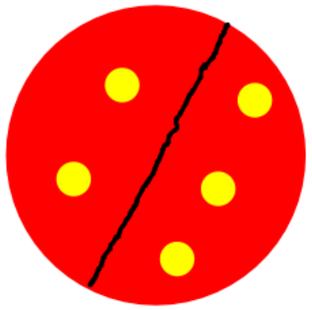

Step four: Write the matching sum including symbols

2 + 3 = 5